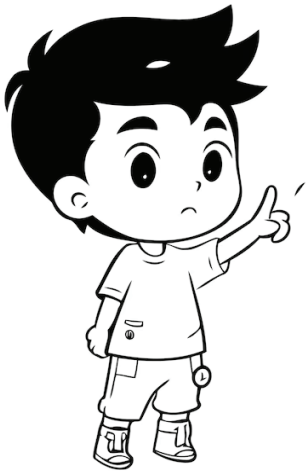

ADDITION

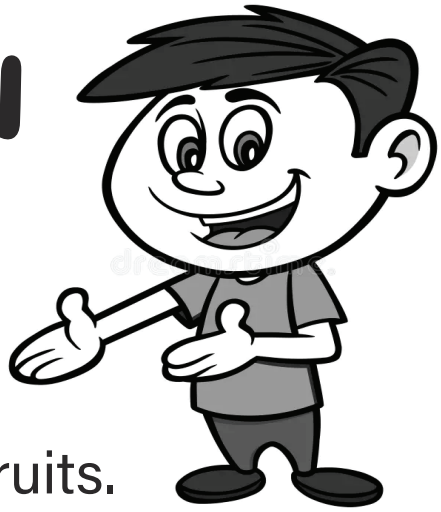

Calculate the total for each group of fruits.

1. 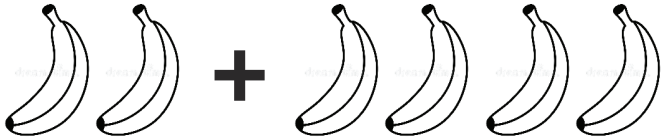 + = ☐

2. 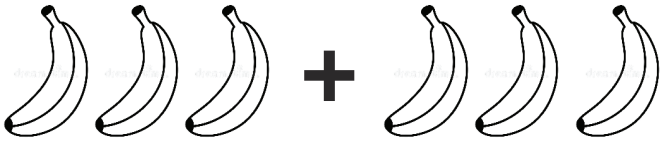 + = ☐

3. 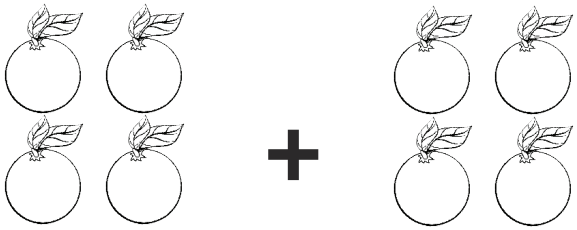 + = ☐

4. 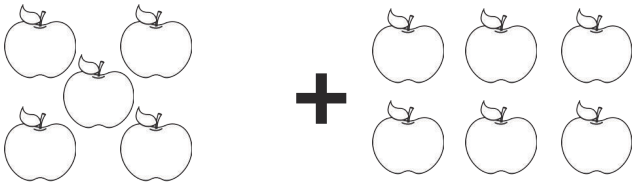 + = ☐

5. 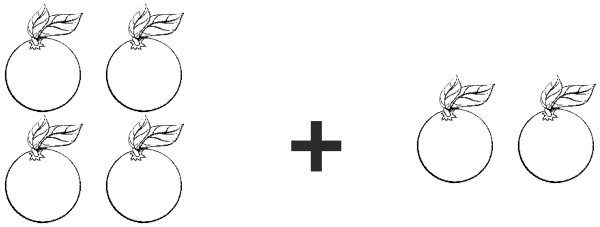 + = ☐